Button boxes

© Busy Lizzie Maths Library 2018
www.thebusylizzie.co.uk

Button boxes

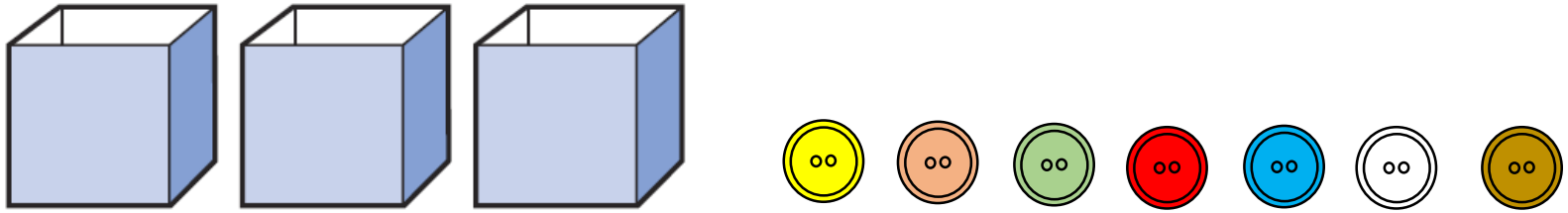

Investigate different ways of putting 7 buttons in 3 boxes.

How many ways can you find?

© Busy Lizzie Maths Library 2018
www.thebusylizzie.co.uk

Button boxes

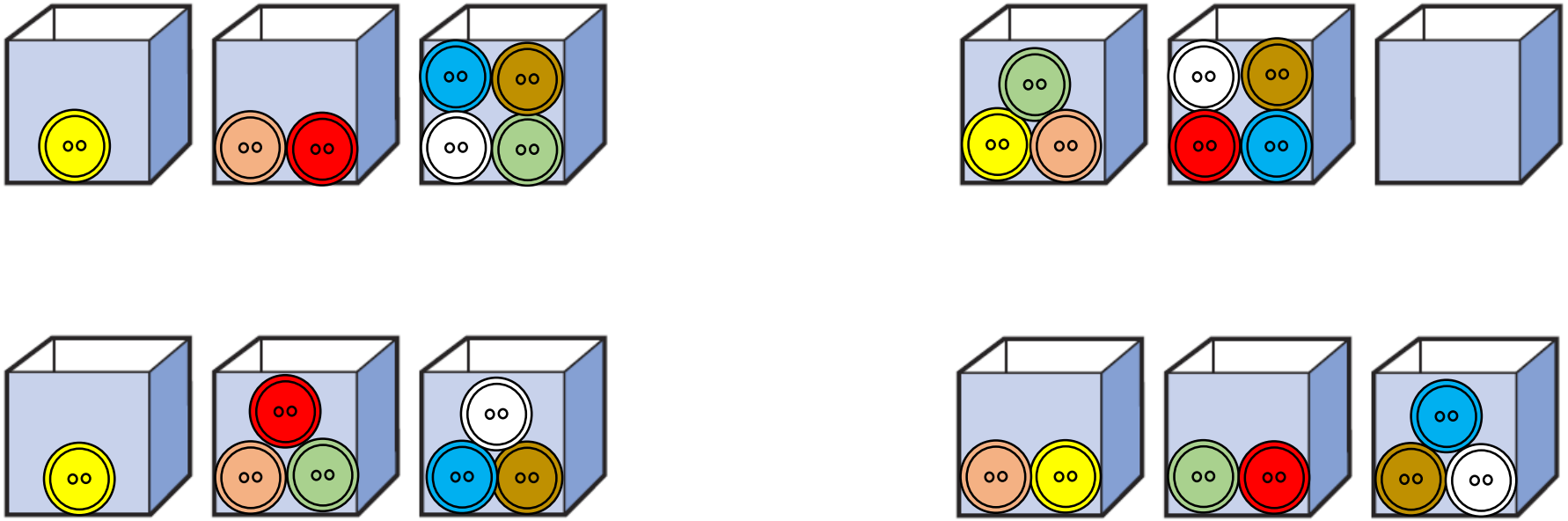

© Busy Lizzie Maths Library 2018
www.thebusylizzie.co.uk

Button boxes

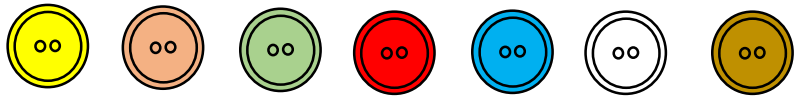

Use a different number of buttons, e.g. 10, 9 or 8 buttons.

Use a different number of boxes, e.g. 2 or 4.

© Busy Lizzie Maths Library 2018
www.thebusylizzie.co.uk